MATEMATICA

# NUMERO 3

*¿Cuántos conejos hay? Colorea el 3.*

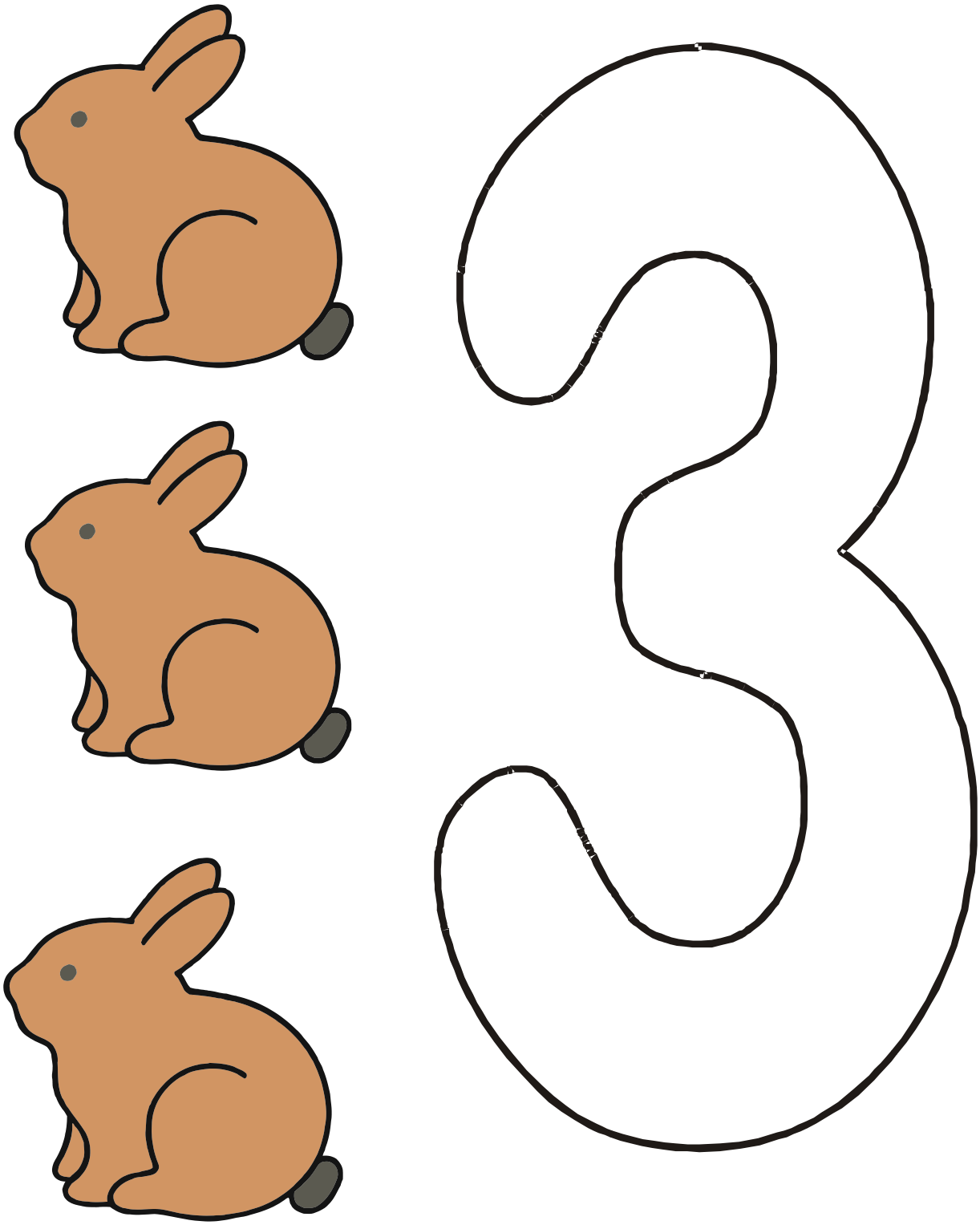

**REPASA EL NÚMERO 3 CON TU DEDITO USANDO TEMPERAS**

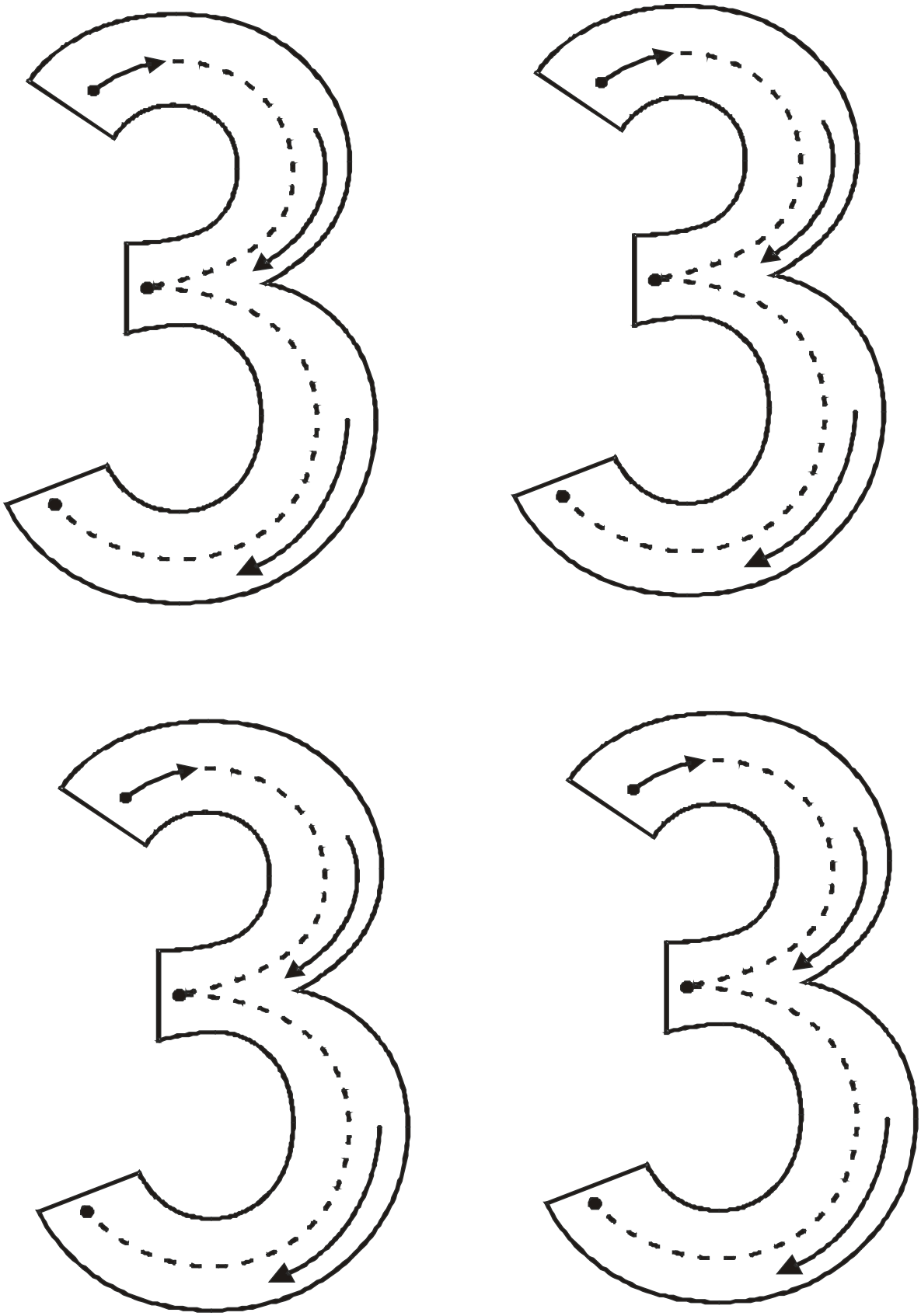

# REPASAR EL NUMERO 3

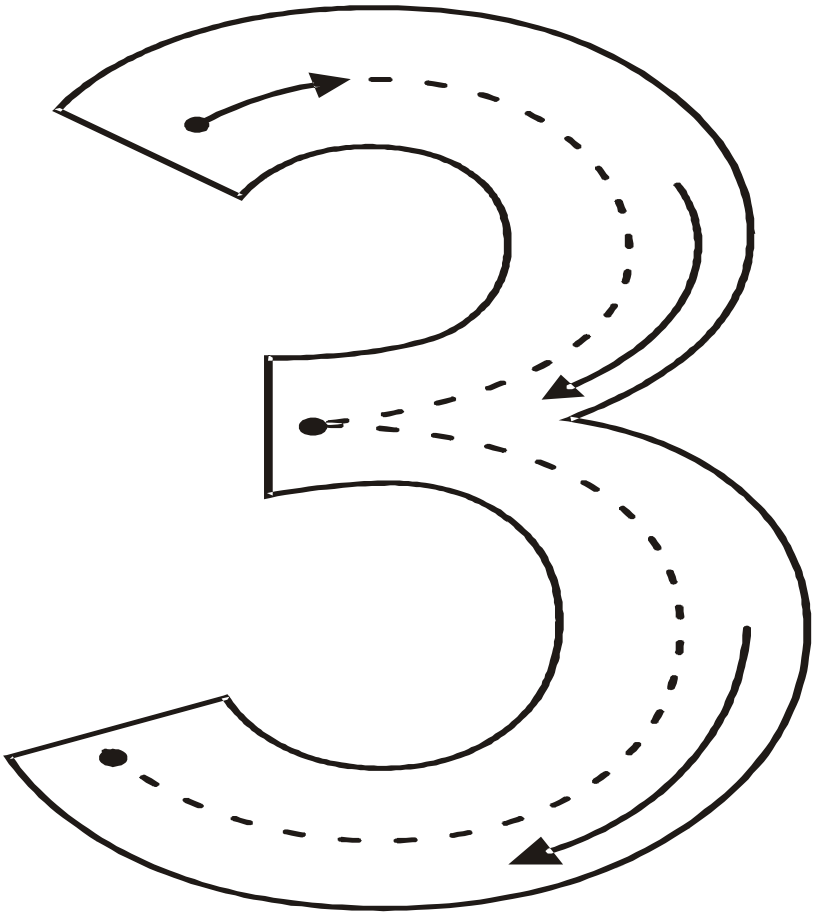

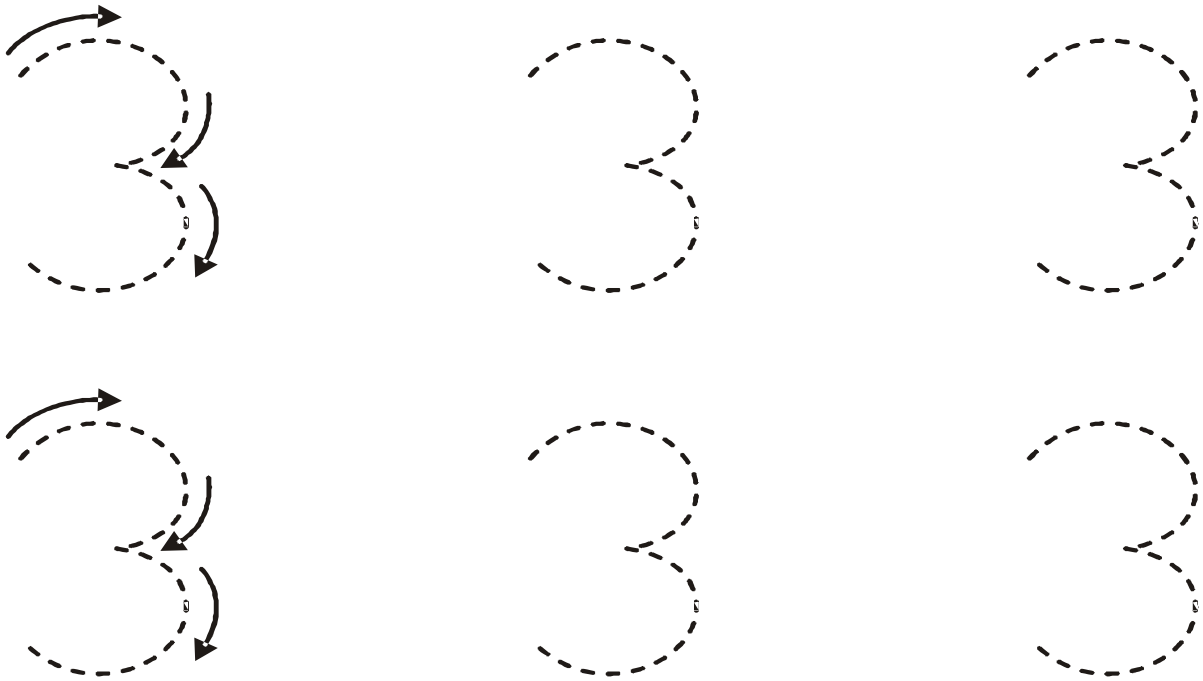

# EVALUACIÓN DEL NÚMERO 3

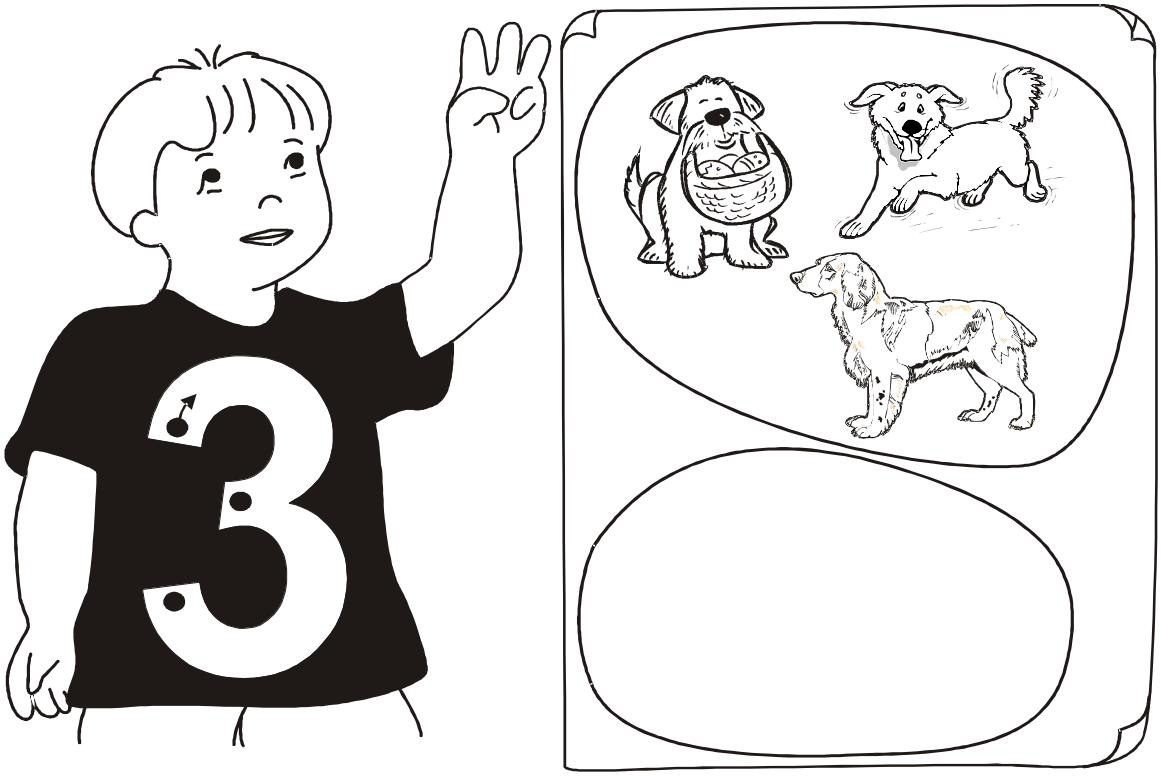

***Pinta el grupo que tiene tres y repasa.***

3 3 3 3 3 3

3 3 3 3 3 3

3 3 3 3 3 3

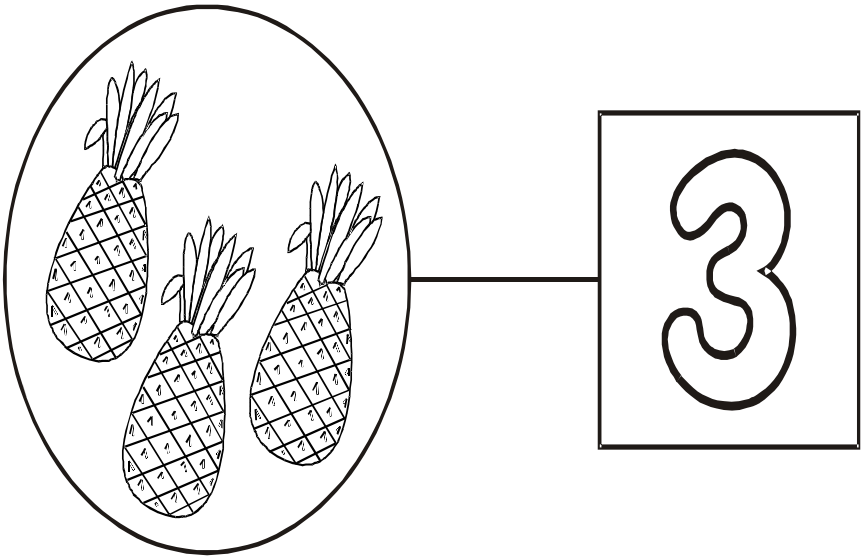

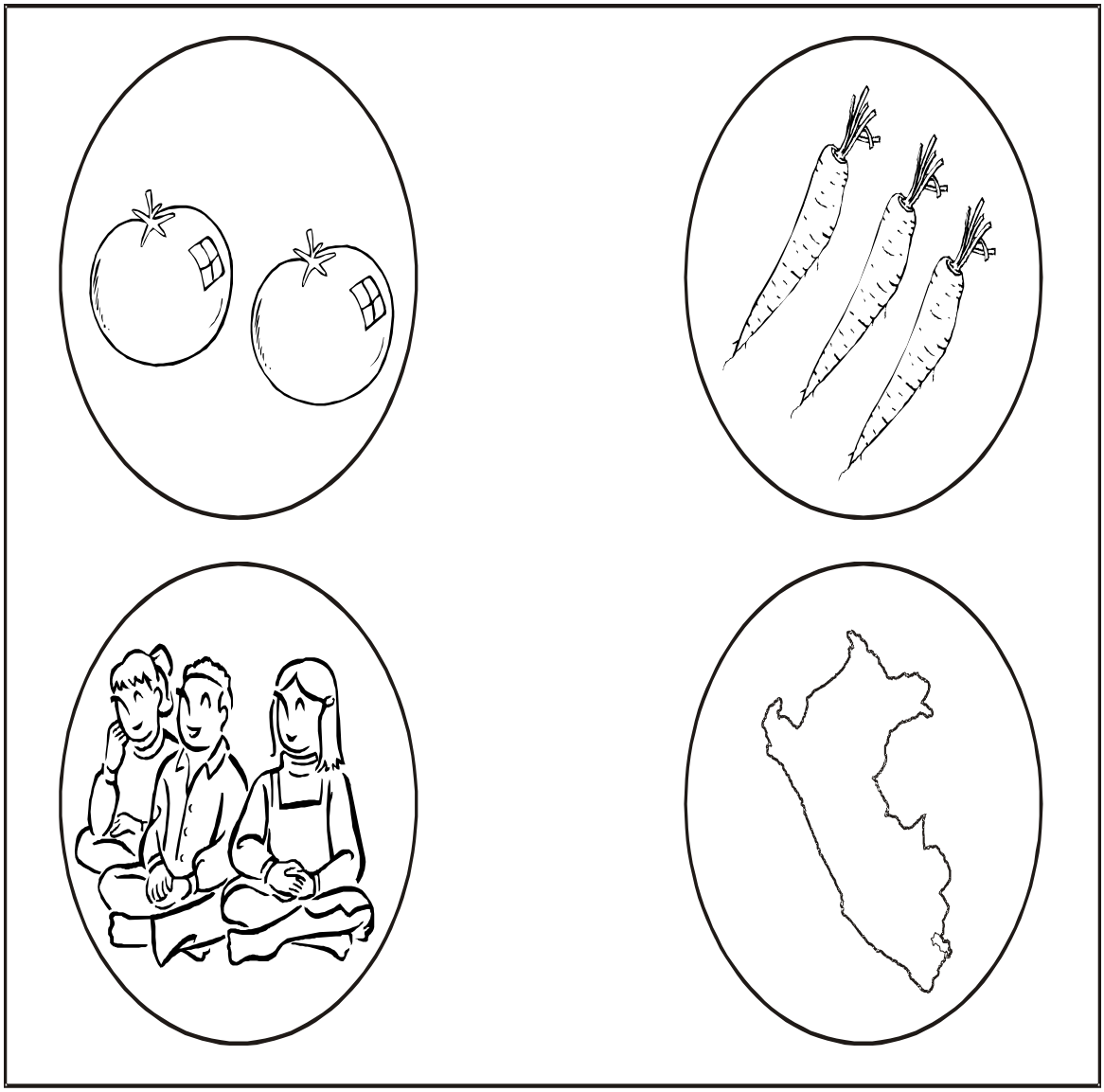

**COLOREA EL CONJUNTO CON 3 ELEMENTOS.**